Unit 1: Lesson 1 Name_____

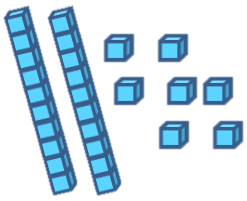

Guided Learning Task 1 – fill in the blanks

_____ tens is _____

_____ ones is _____

_____ and _____ is _____

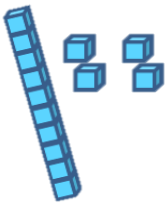

_____ tens is _____

_____ ones is _____

_____ and _____ is _____

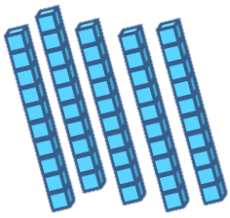

_____ tens is _____

_____ ones is _____

_____ and _____ is _____

Independent Learning Tasks –

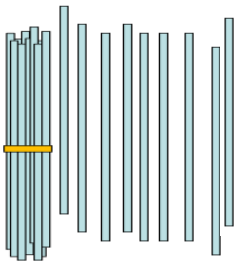 _____ ten and __9__ ones is __19__	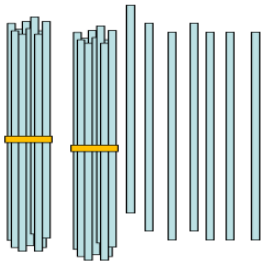 __2__ tens and _____ ones is _____
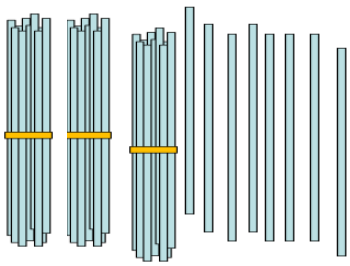 _____ tens and _____ ones is __38__	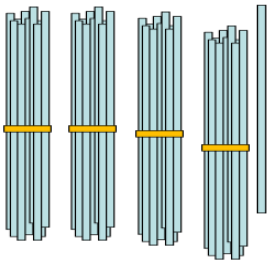 _____ tens and _____ ones is _____

© Lancashire Mathematics Team – Lancashire County Council 2019

_____ tens and _____ ones is _____	_____ tens and _____ ones is _____
_____ tens and _____ ones is _____	_____ tens and _____ ones is _____

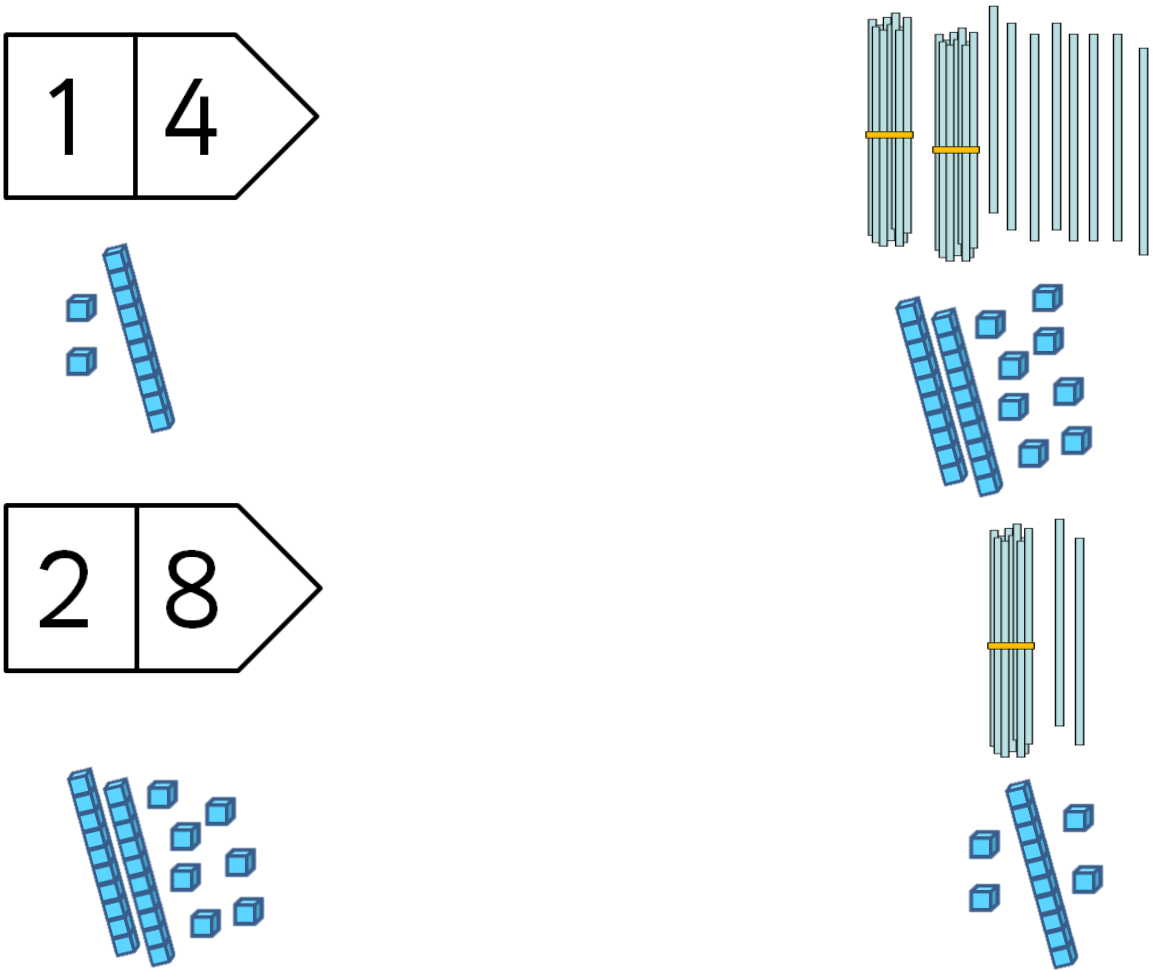

Match the numbers that are the same.

© Lancashire Mathematics Team – Lancashire County Council 2019