Unit 1: Lesson 1 Name_____

Guided Learning Task 1 – write number

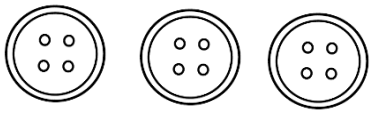	3
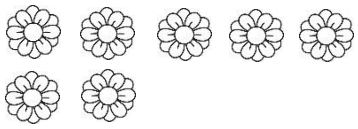	
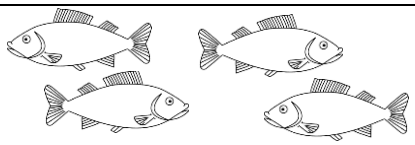	

Guided Learning Task 2 – draw amount

	2
	5

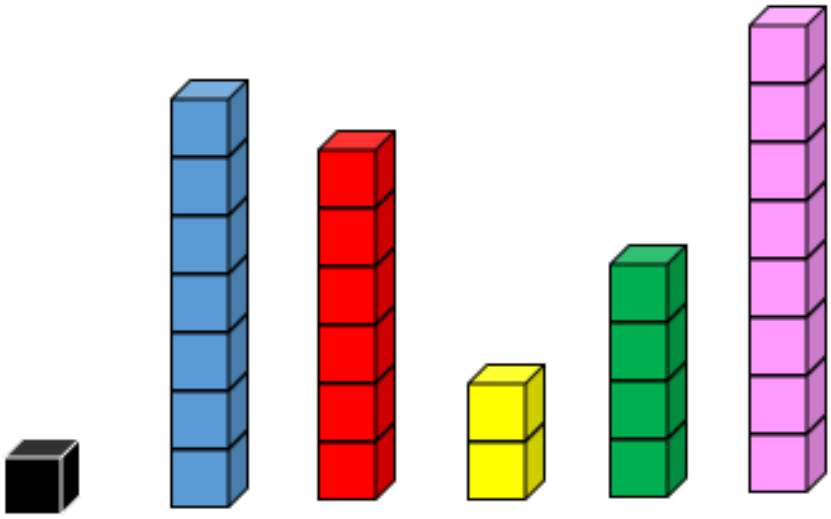

Guided Learning Task 3 – put amounts on the block graph

black	blue	red	yellow	green	pink

© Lancashire Mathematics Team – Lancashire County Council 2019

Independent Learning Tasks

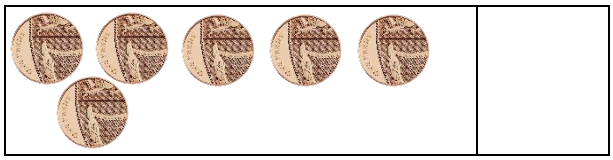

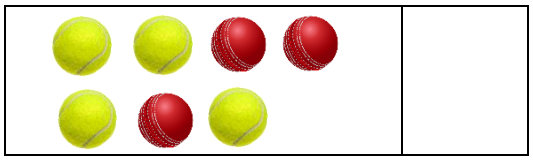

Draw **more** items to match the number

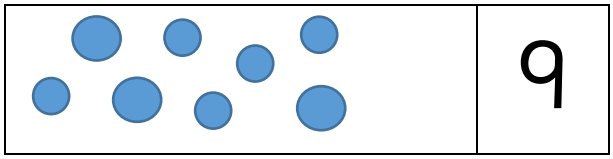

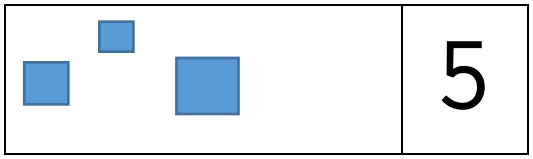

Tick the amounts showing 3

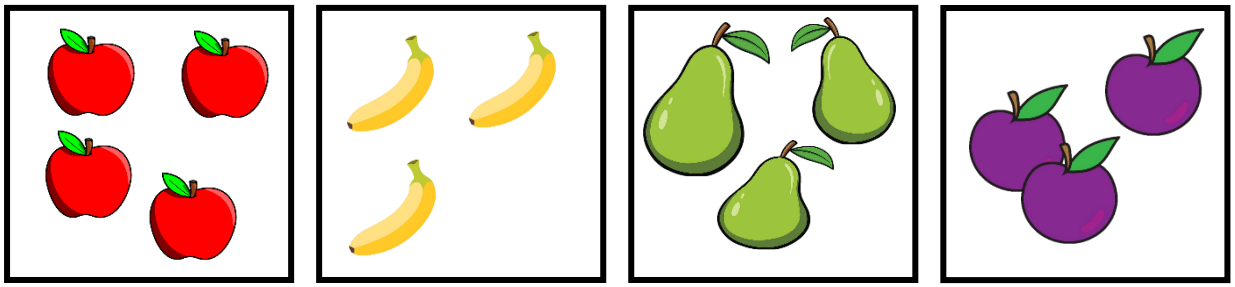

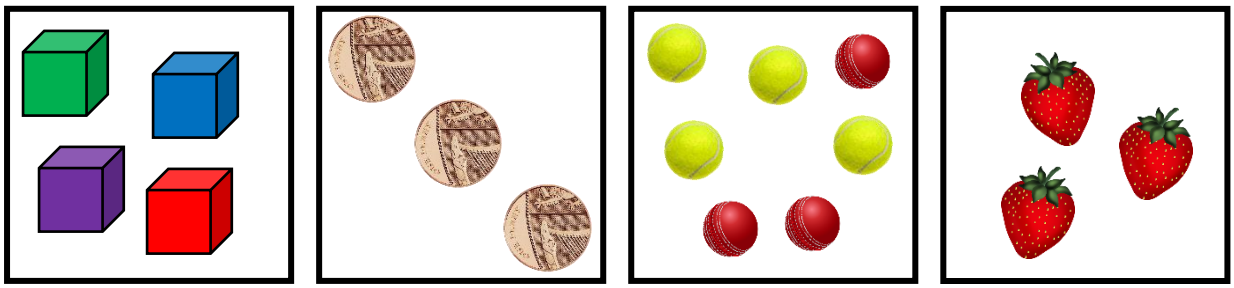

Match the numbers to the correct picture amounts

3 8 4 1 7

© Lancashire Mathematics Team – Lancashire County Council 2019